NAME _____ DATE _____

SUBTRACTION

Find how many left in each box and write the correct number.

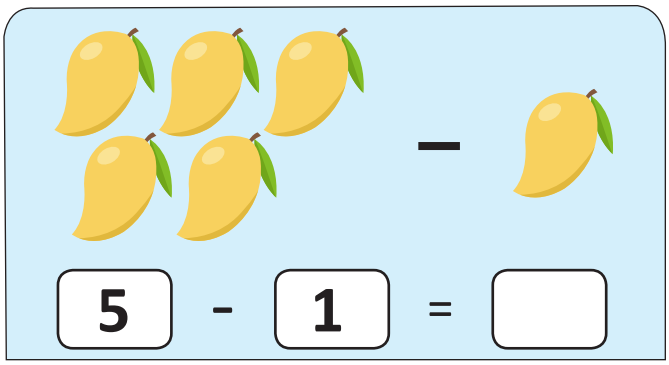

5 - 1 = ☐

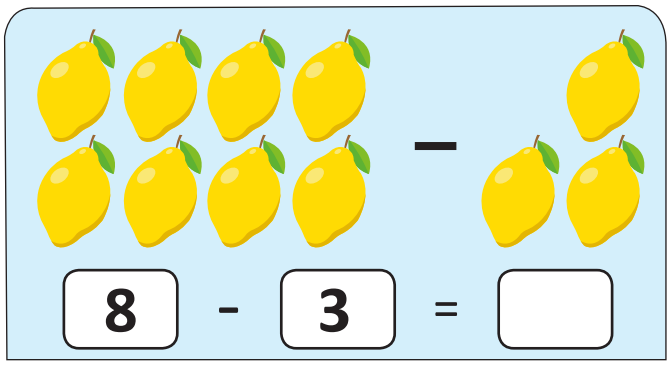

8 - 3 = ☐

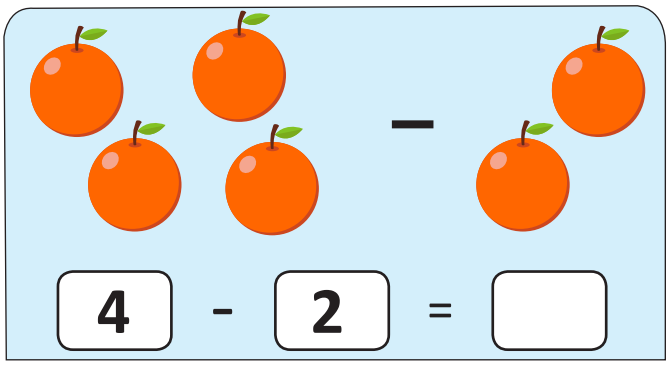

4 - 2 = ☐

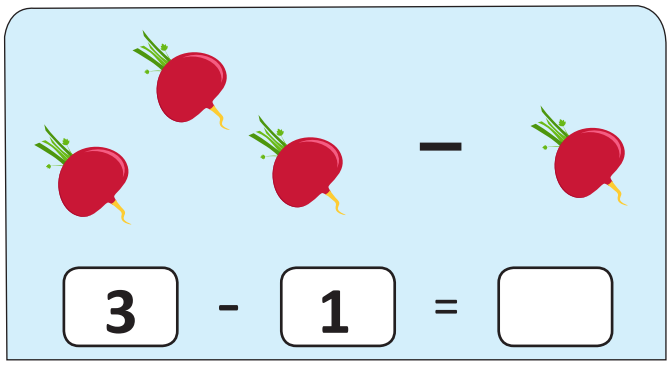

3 - 1 = ☐

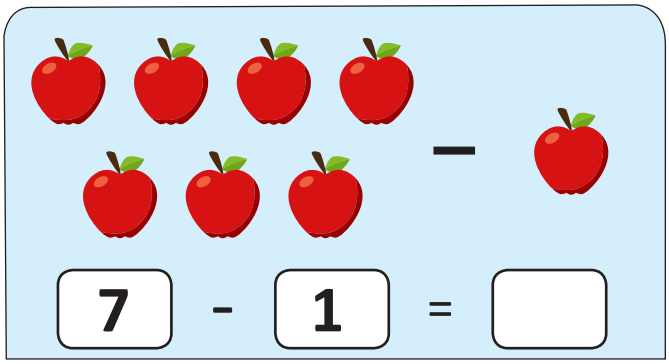

7 - 1 = ☐

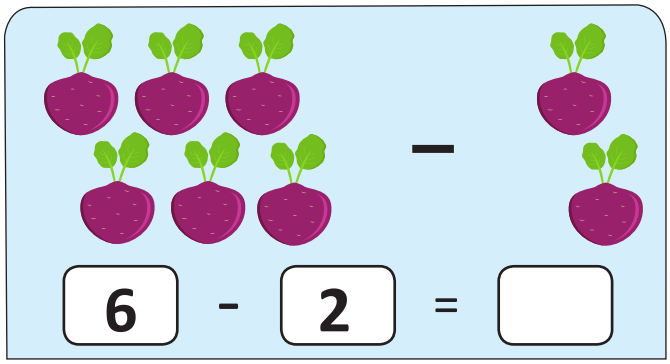

6 - 2 = ☐

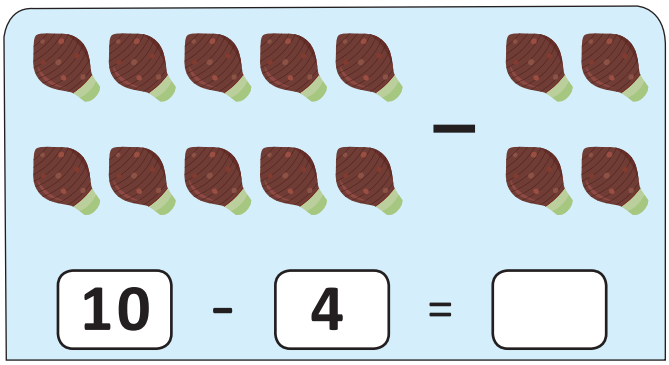

10 - 4 = ☐

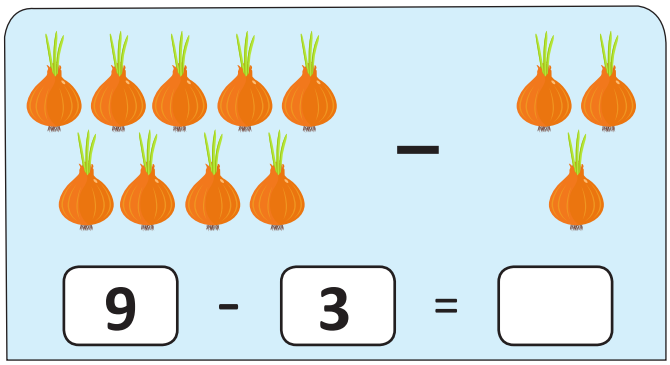

9 - 3 = ☐

edubuzzkids.com © 2013. All Rights Reserved.